Andy and Alice Move on to the Nines

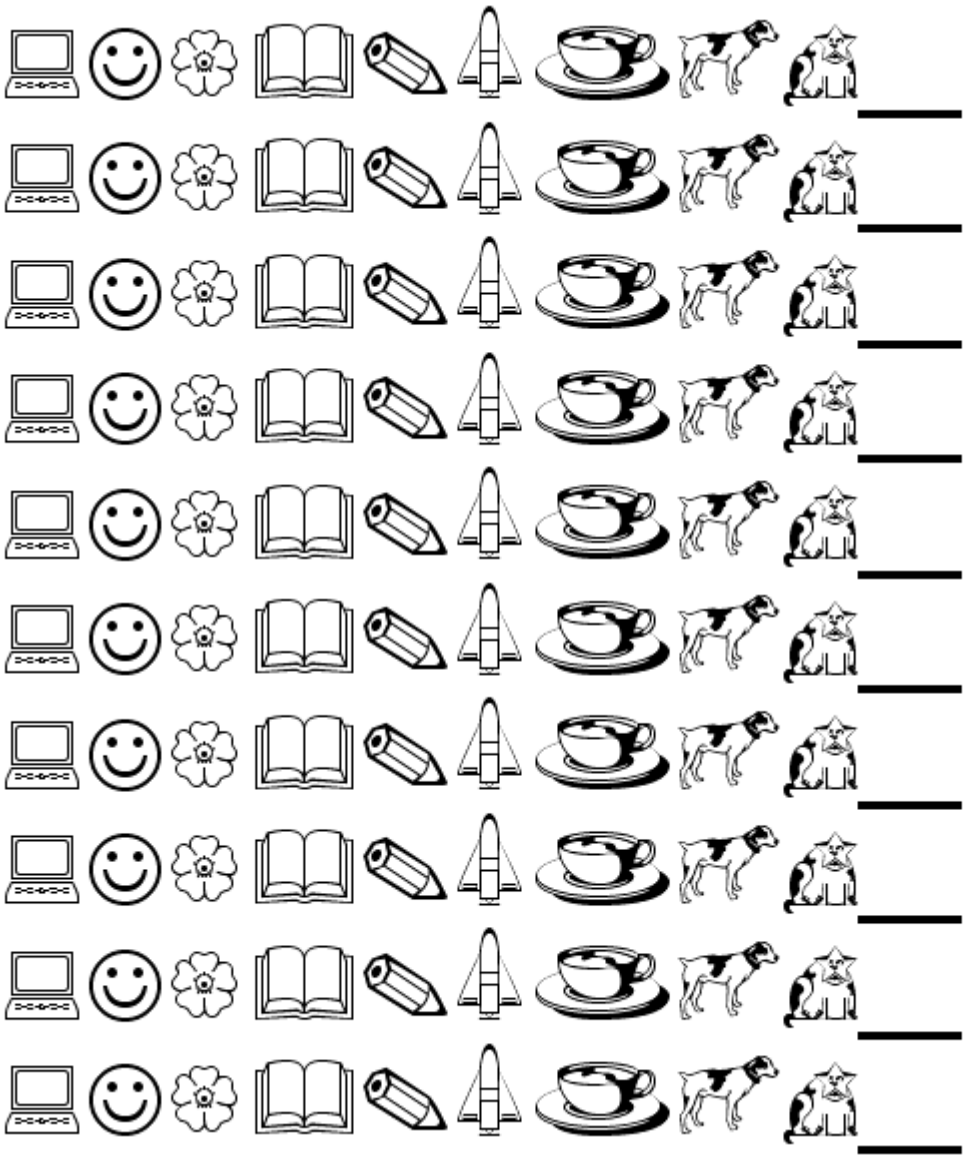

Write how many items **altogether** at the end of each row.